Atividades de multiplicação

2º ano

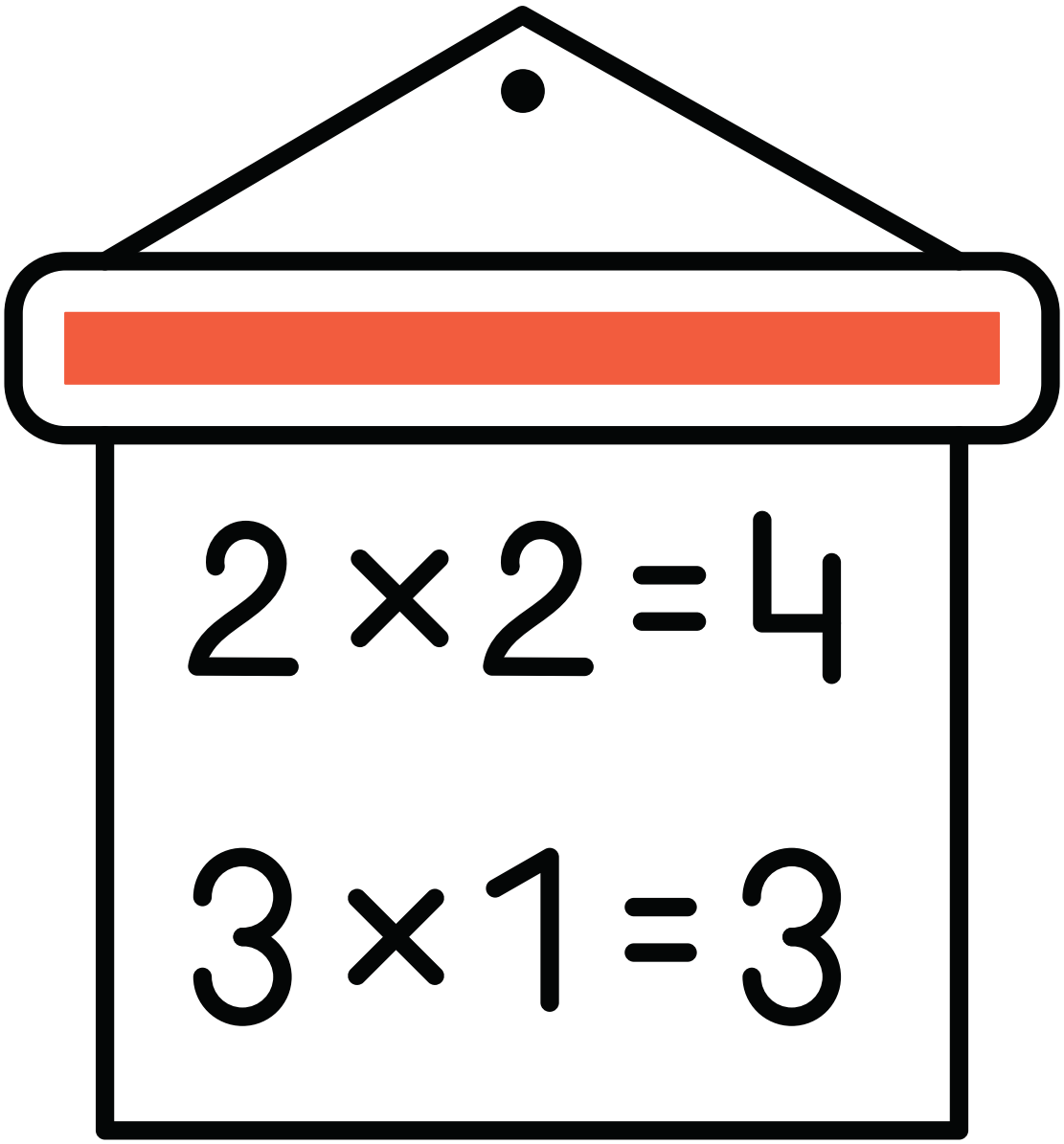

1.

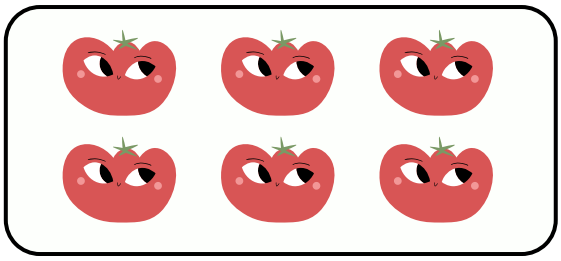

Multiplicação é adição!

Escreva a adição correspondente e, em seguida, a multiplicação.

3 + 3 =

2 x 3 =

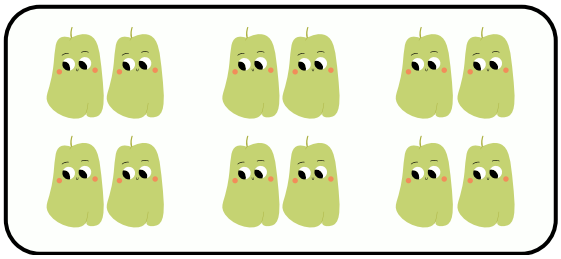

4 + 4 + 4 =

3 x 4 =

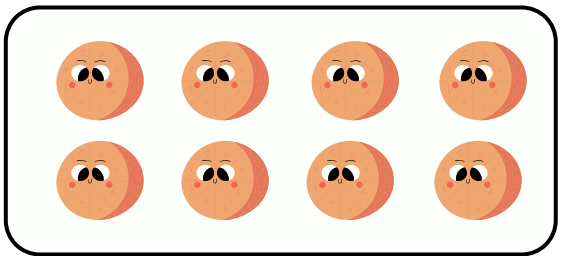

2+2+2+2=

4 x 2 =

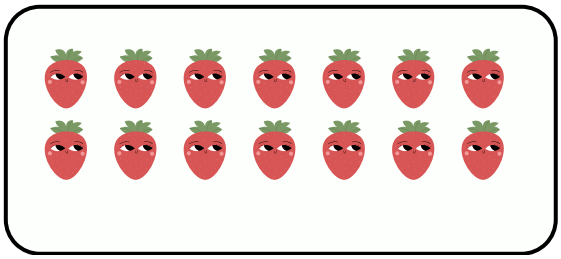

7+ 7 =

2 x 7 =

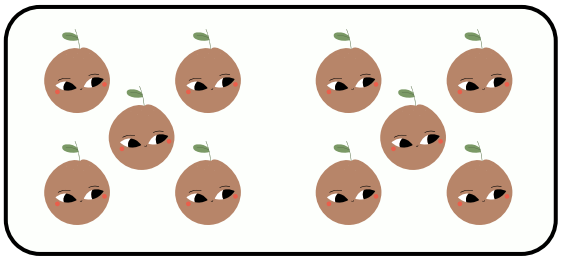

5 + 5 =

2 x 5 =

2. Pinte o resultado correto

Pinte o círculo que contém o resultado correto.

3 x 5 =

3 x 4 =

4 x 1 =

5 x 5 =

10 x 2 =

3 x 3 =

3. Probleminhas de multiplicação

Resolva.

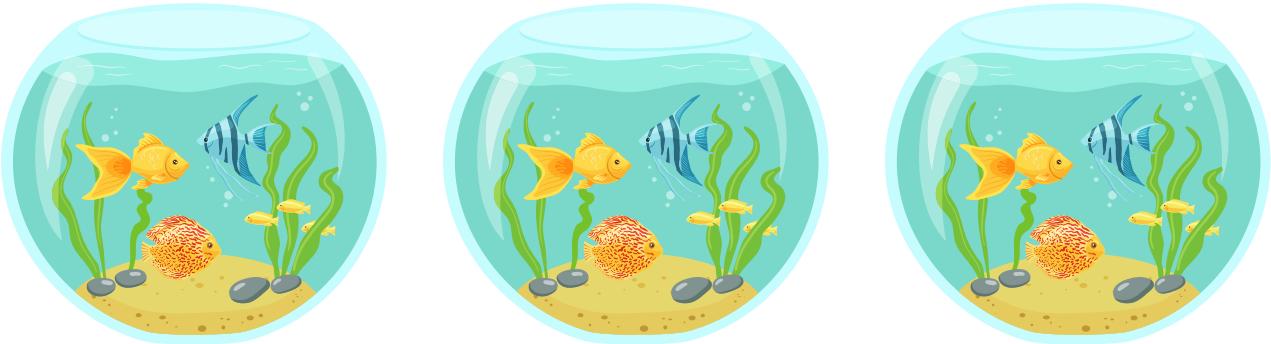

Ana tem 3 aquários. Em cada aquário, ela colocou 3 peixinhos. Quantos peixinhos ela tem no total?

Conta: _____ x _____ = _____
Resposta: Ela tem _____ peixinhos.

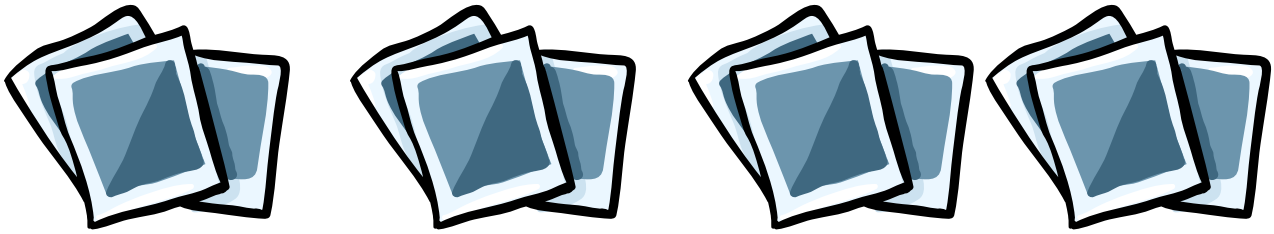

Pedro comprou 4 pacotes de figurinhas. Em cada pacote vêm 3 figurinhas. Quantas figurinhas Pedro comprou?

Conta: _____ x _____ = _____
Resposta: Pedro comprou _____ figurinhas.

Mais recursos
EDUCATIVOS EM

educlub

www.educlub.com.br